1 trek een lijn.

a.

1 2 4 6 8 9 11

5 3 7 10

b.

5 9 11 12 15

7 8 6 10 14 13

c.

12 15 16 20

11 10 13 14 17 18 19

2 trek een lijn.

a.

1 3 5 6 10 11

7 2 4 9 8

b.

4 5 8 10 11

6 9 12 7 14 13

c.

9 14 19

11 13 10 12 17 15 18 16

3 hoeveel? trek een lijn.

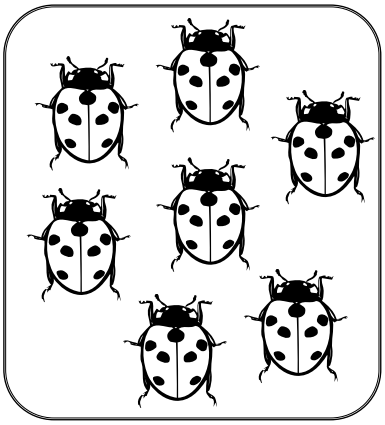

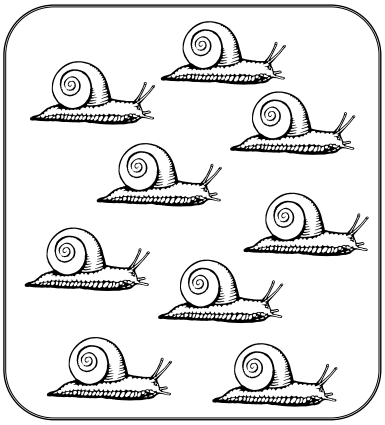

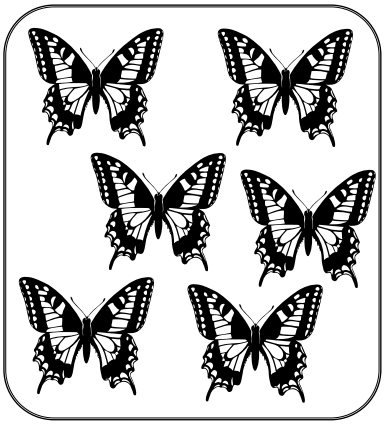

6	7	8	9

4 hoeveel zie je niet? teken het in de dichte hand.

a.

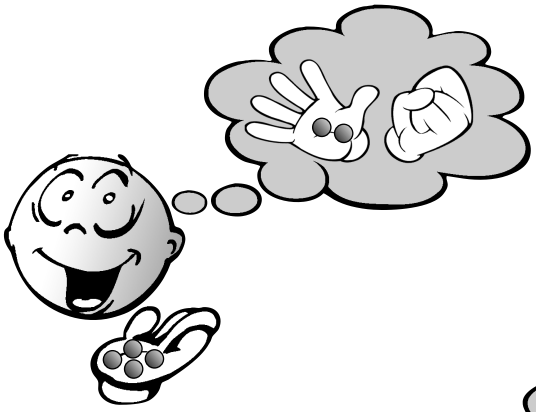

b.

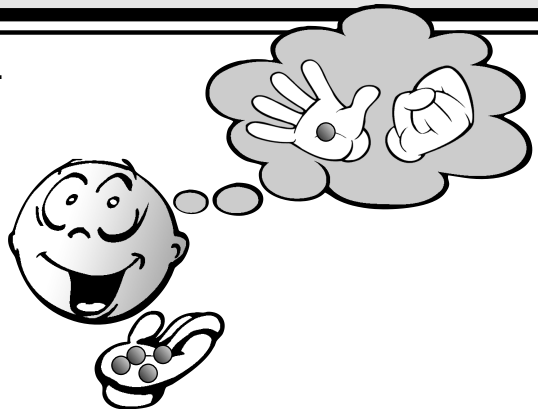

c.

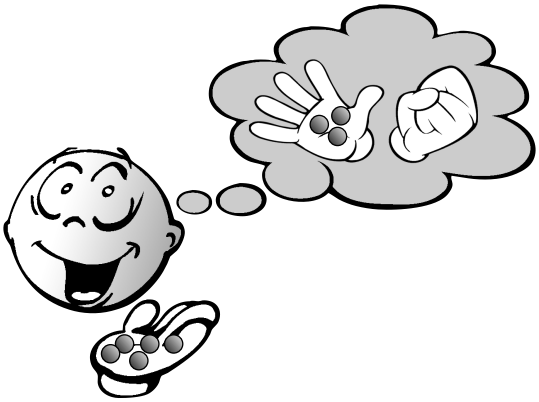

1 getallendictee.

a.	b.

2 schrijf de getallen.

1									
2									
3									
4									
5									
6									
7									
8									
9									
10									

3 hoeveel? schrijf het op.

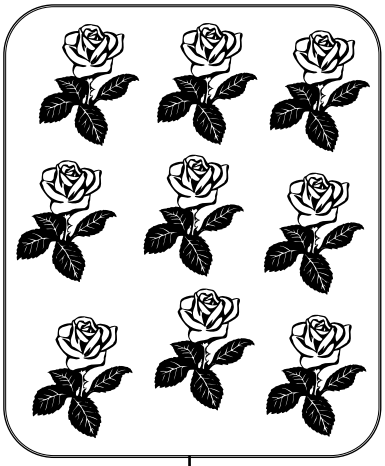

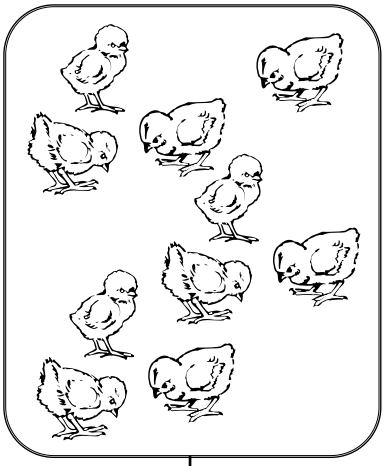

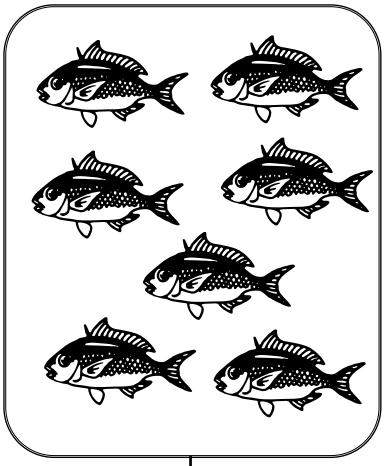

4 trek een lijn.

a.

3	4			7	8		10	11		13

5 9 6 12

b.

7				11	12	13			16	

9 10 8 14 17 15

c.

		12			15	16				20

10 13 14 18 19 11 17

5 schrijf de getallen.

a.

2		4	5				9	10		12

b.

5	6		8		10		12			

c.

			11				15	16		18		

6 hoeveel zie je niet? teken het in de dichte hand.

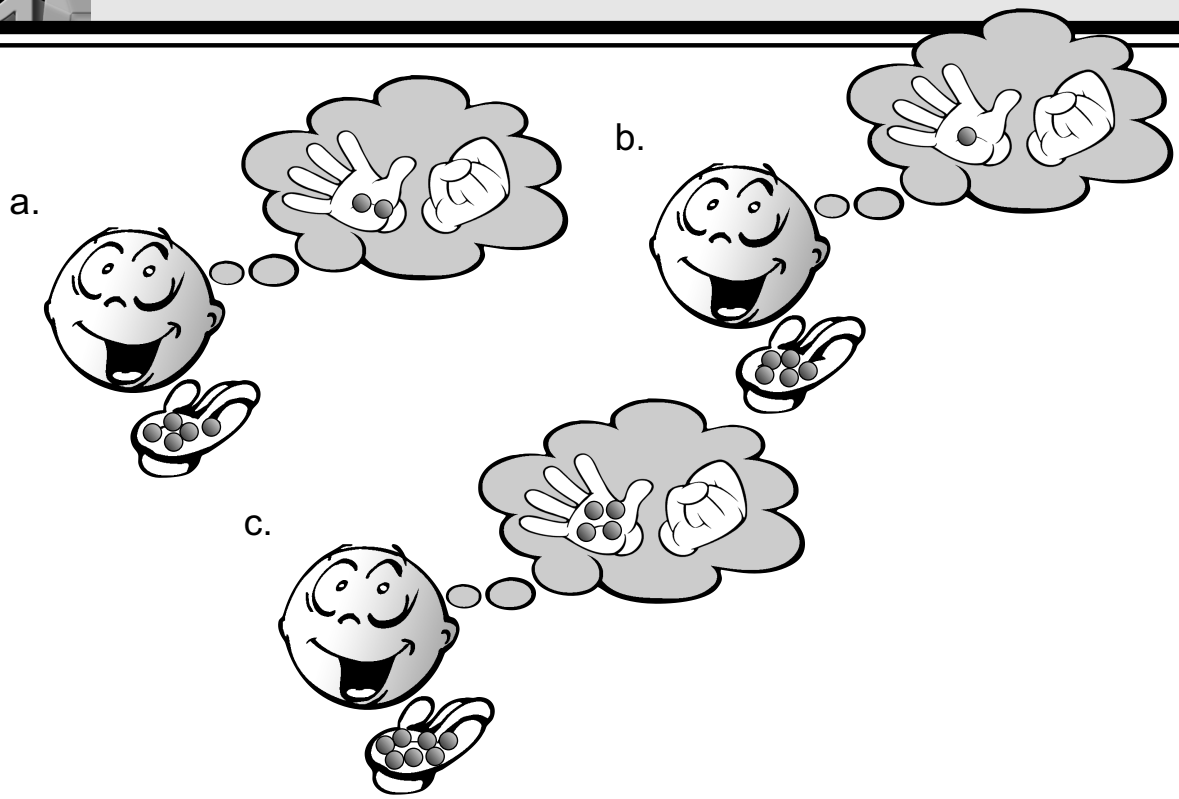

1 trek een lijn.

a.

2 4 7 9

0 10

b.

1 3 6 8

0 10

2 maak af.

a.

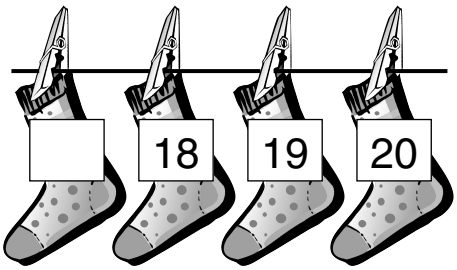

b.

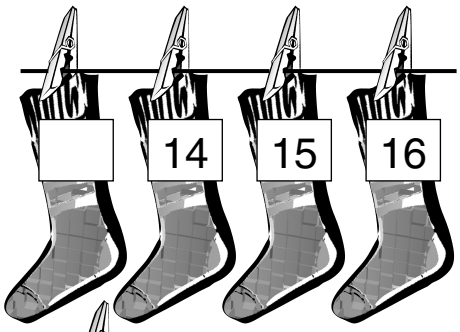

c.

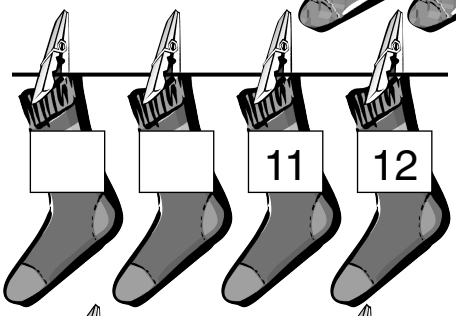

d.

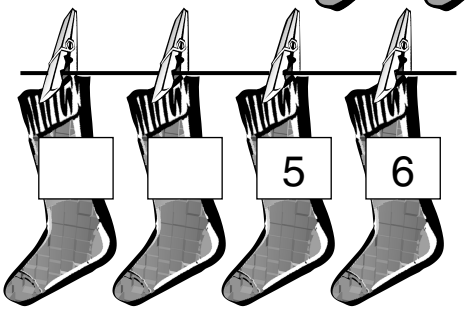

e.

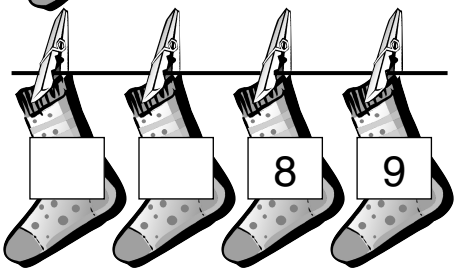

3 hoeveel? schrijf op.

a.

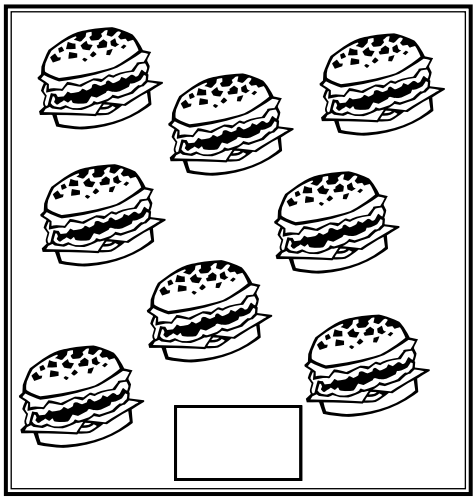

b.

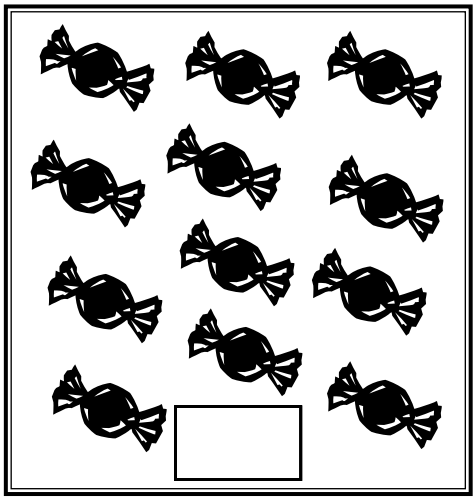

c.

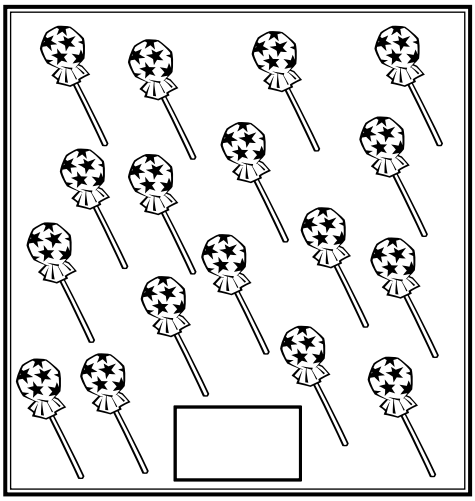

d.

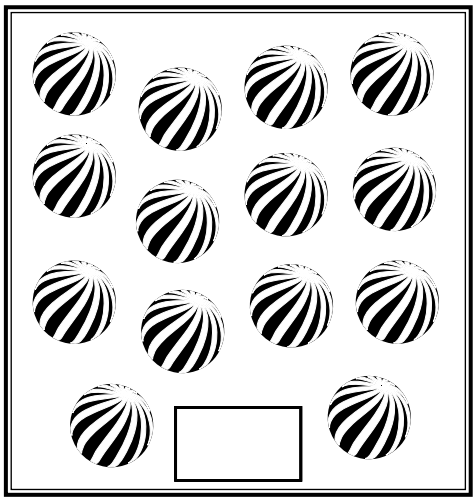

e.

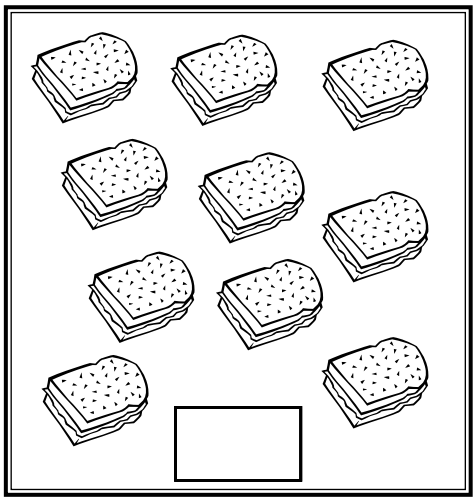

hoeveel zie je niet? schrijf de getallen op.

a.

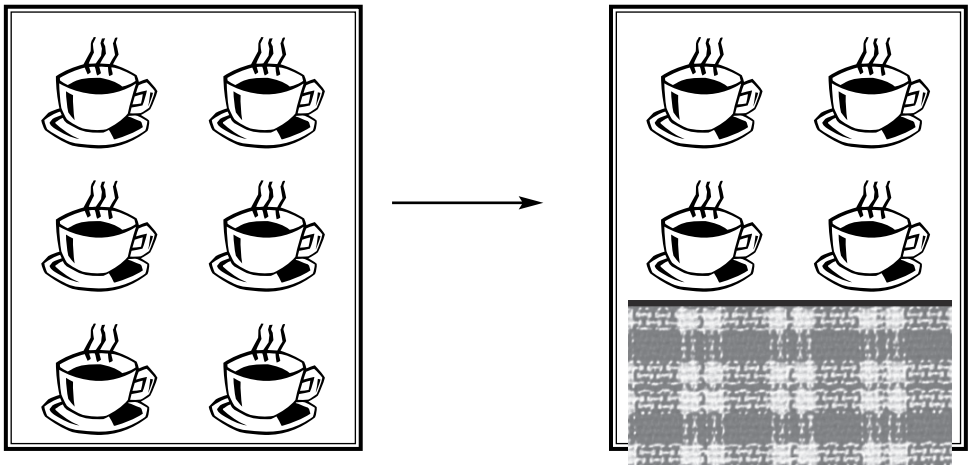

.....

b.

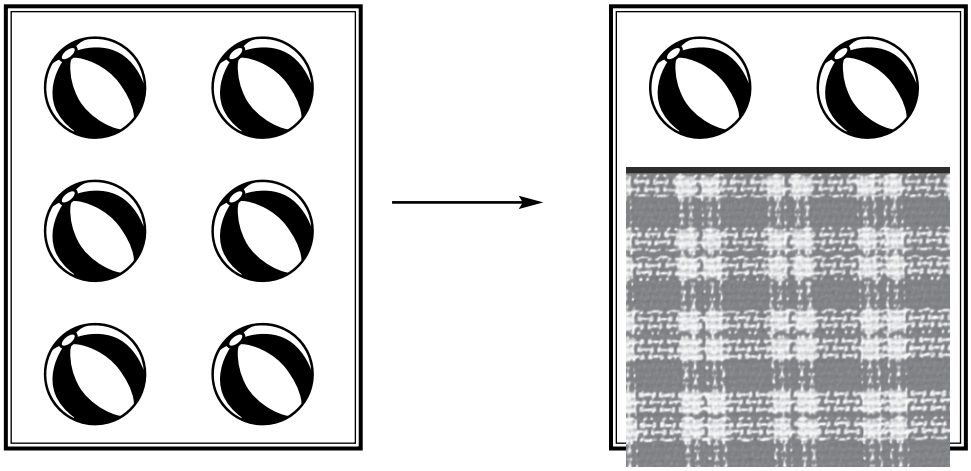

.....

c.

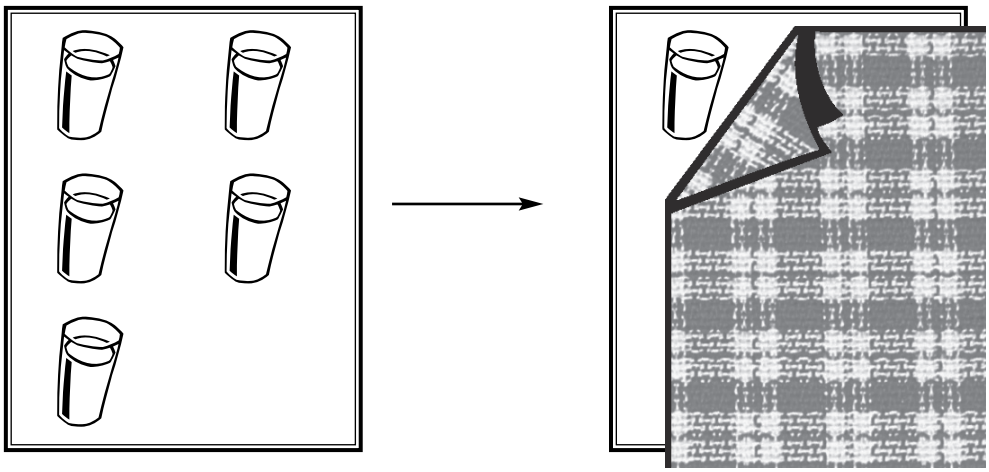

.....

1 getallendictee.

a. b. c.

2 hoeveel zie je niet? schrijf het op.

a.

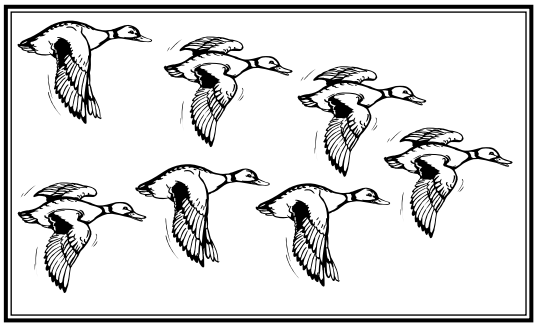

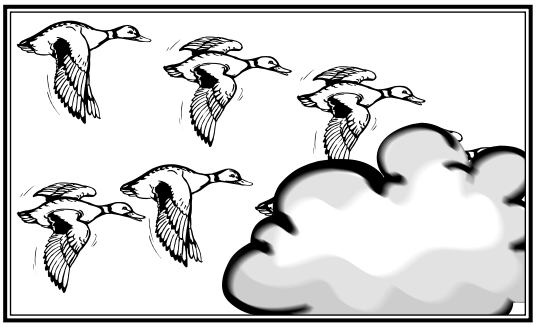

.....

b.

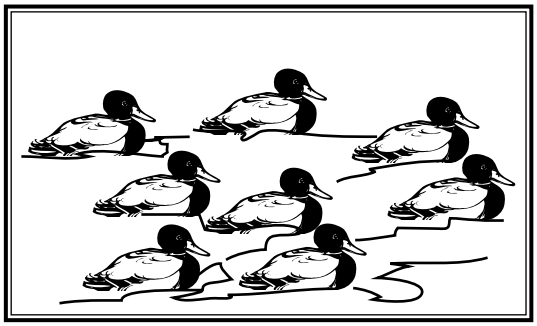

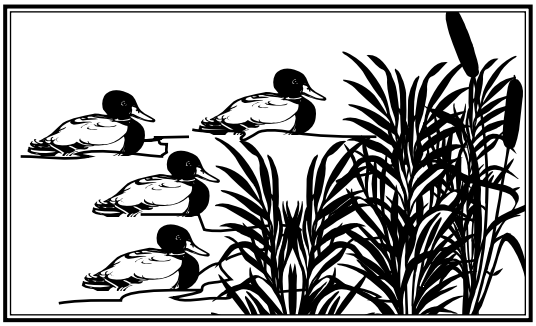

.....

3 hoeveel zie je niet? schrijf het op in de dichte hand.

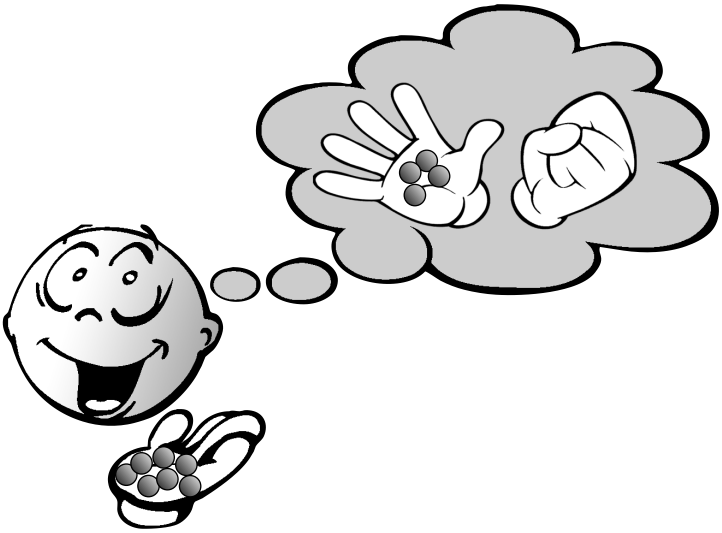

4 trek een lijn.

a.

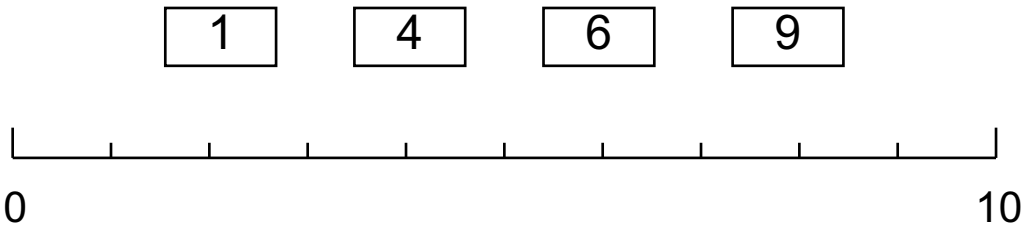

b.

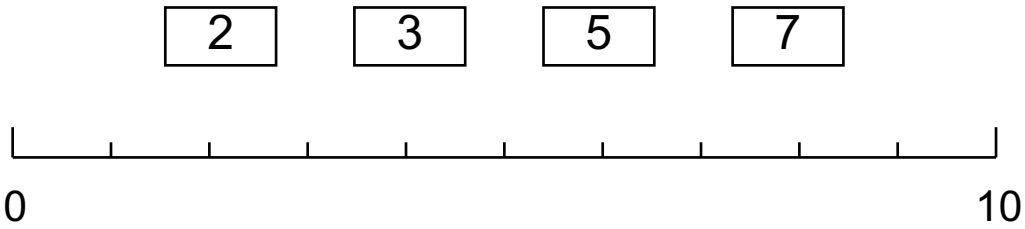